May 1, 2011

Coordinate Grid

Name: _____

Date: _____

Directions: Find the coordinates of the following items. Then write the coordinate pairs on the lines beside each items. Connect the points when you have finished.

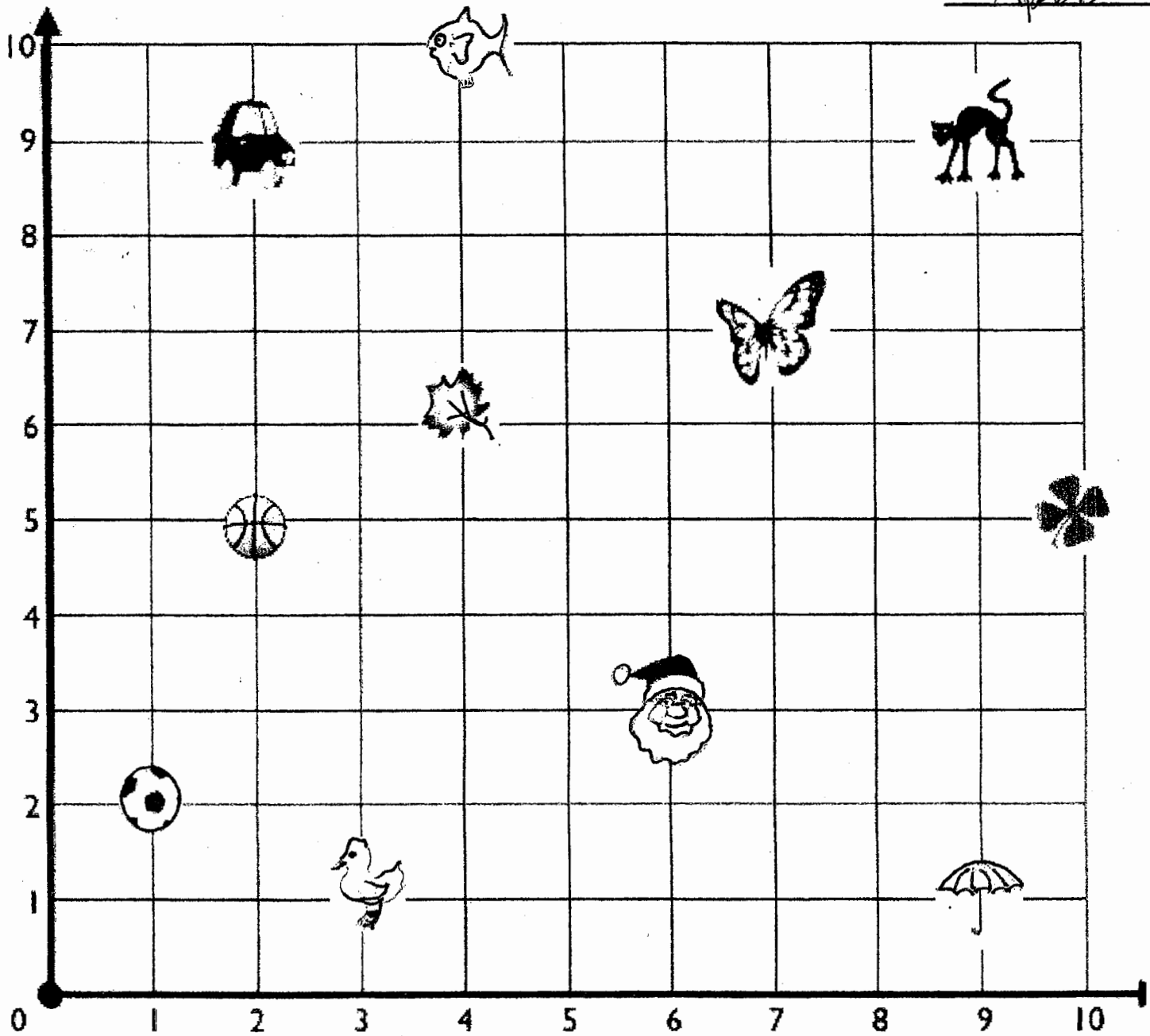

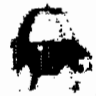
(2, 9)

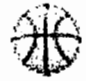
_____

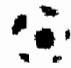
_____

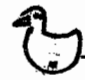
_____

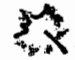
_____

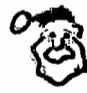
_____

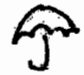
_____

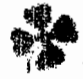
_____

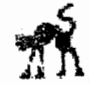
_____

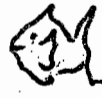
_____

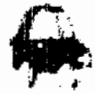
_____

(5, 5)
(3, 9)
(4, 7)
(7, 10)
(0, 0)
(0, 9)
(6, 1)
(9, 4)
(2, 3)

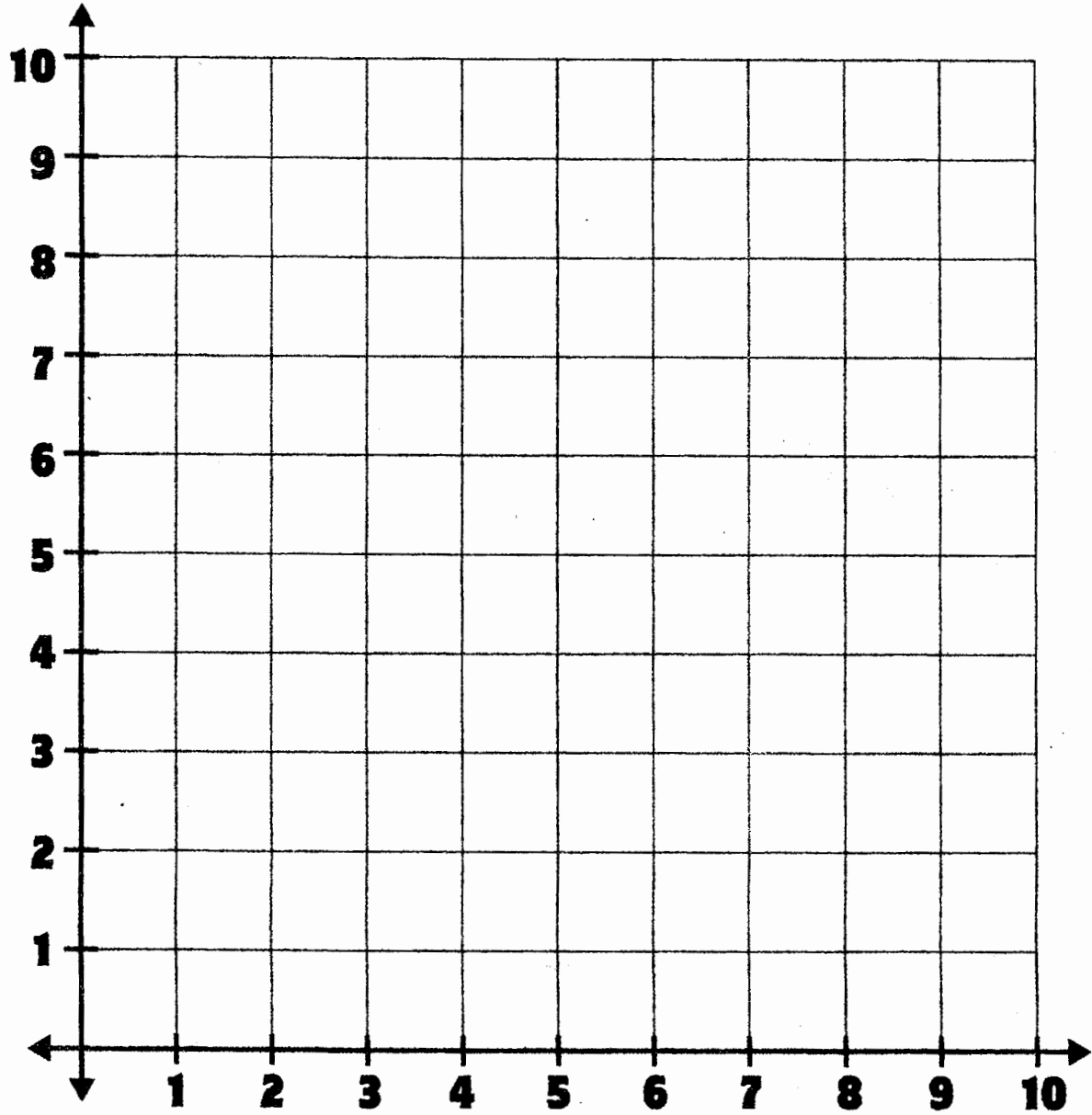

© LoveLearning 2015